N4 Applications of Maths – Scale Drawings

1.

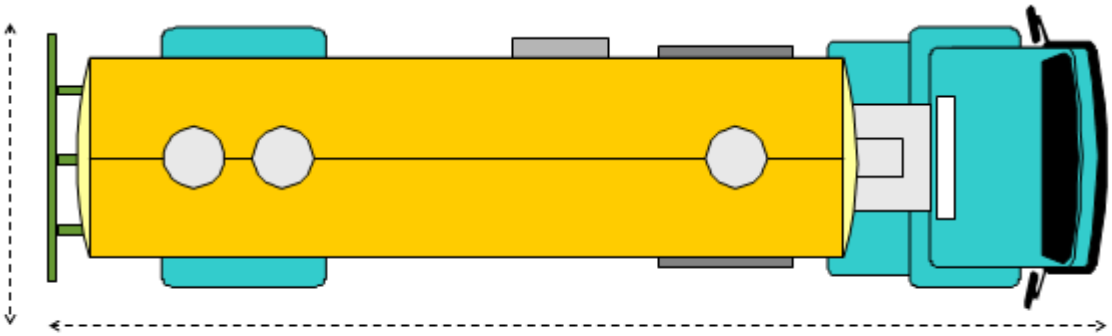

This is a scale drawing of an articulated lorry

SCALE: 1cm represents 1m

(a) Measure the length and breadth of the drawing.
(b) Use the scale given to write down the actual length and breadth of the lorry.

2.

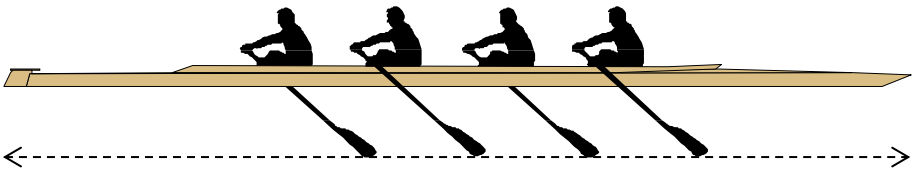

What is the actual length of this boat?

SCALE: 1cm represents 2m

3.

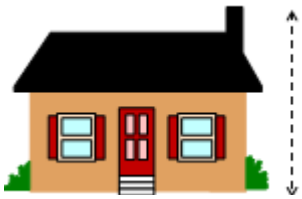

What is the actual height of this house?

SCALE: 1cm represents 4m

4. A giraffe is measured to be 3m tall in real life. Make a scale drawing of the giraffe using the scale 1cm = 0.25m.